Cloud Graphing

Jane observed the clouds twice a day for 2 weeks. She used tally marks to record how many of each cloud she observed. Create a bar graph showing the number of different clouds Jane saw. Remember to give your graph a title and label the axis on the graph.

Cumulus Cloud	𝍸 𝍷
Stratus Cloud	𝍷 𝍷 𝍷 𝍷
Cirrus Cloud	𝍷 𝍷
Nimbus Cloud	𝍷 𝍷 𝍷